Oppgave 1)

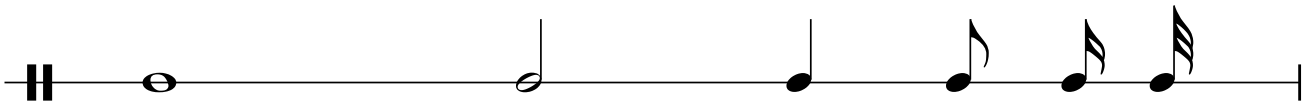

Hva heter notene (noteverdier) ?

A  B  C  D  E  F

A=

B=

C=

D=

E=

F=

Oppgave 2)

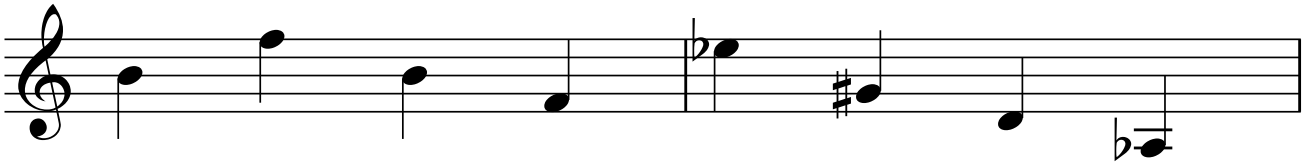

G-nøkkel: Hvilke toner?

Oppgave 3)

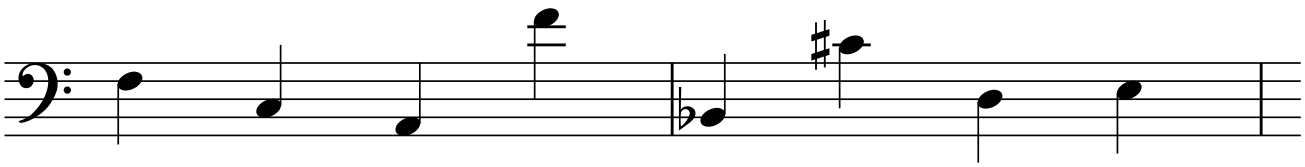

F-nøkkel: Hvilke toner?

Oppgave 4)

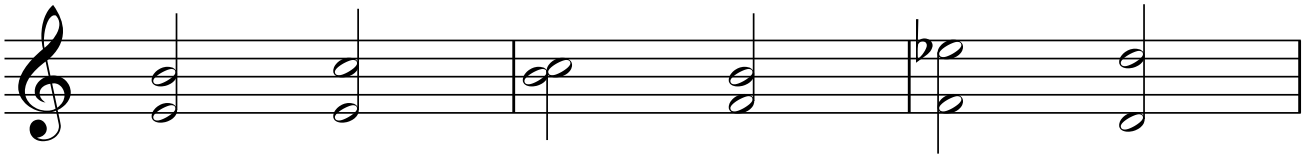

Hva heter disse intervallene?

Oppgave 5)

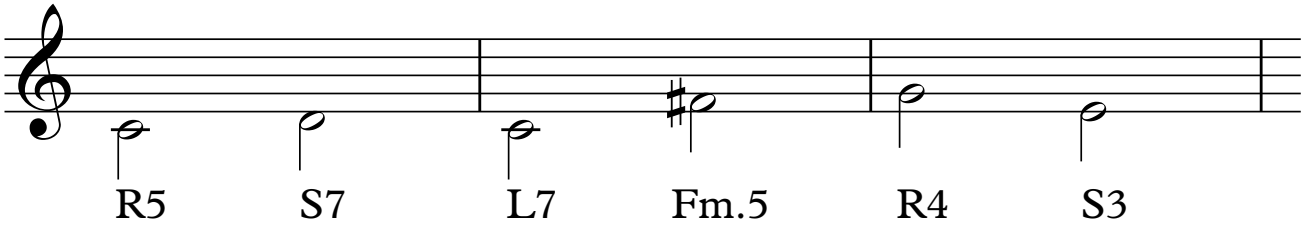

Intervall: Noter riktig tone over

Oppgave 5) Noter følgende skalaer med faste fortegn

C-dur

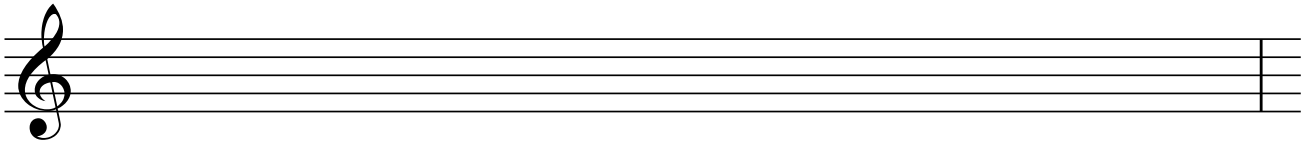

A-moll

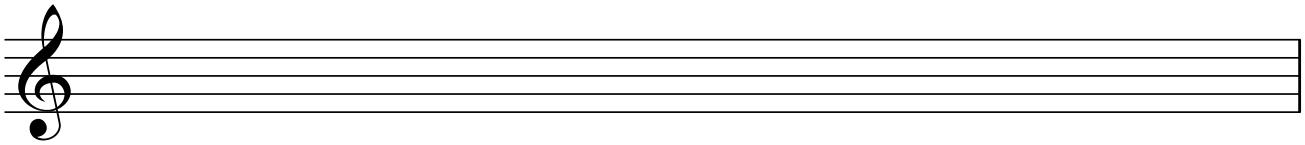

D-moll

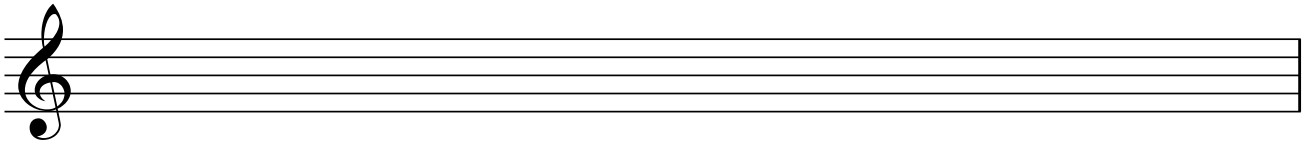

F-moll

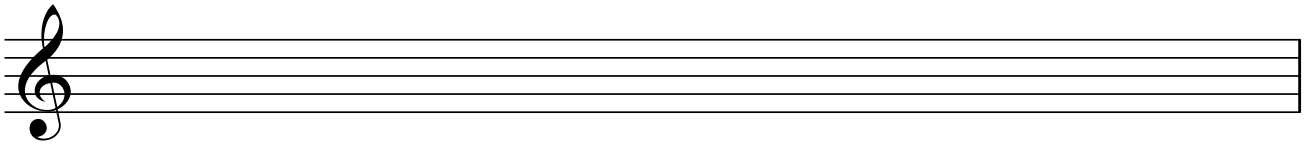

G-moll

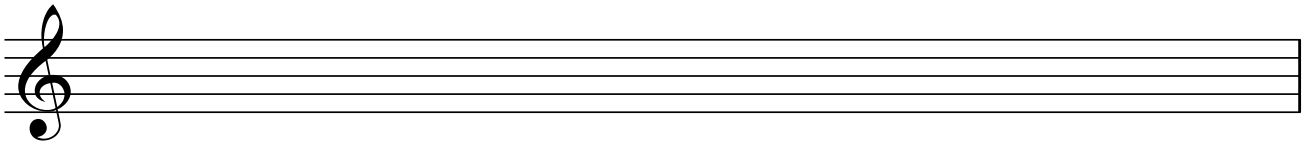

H-dur

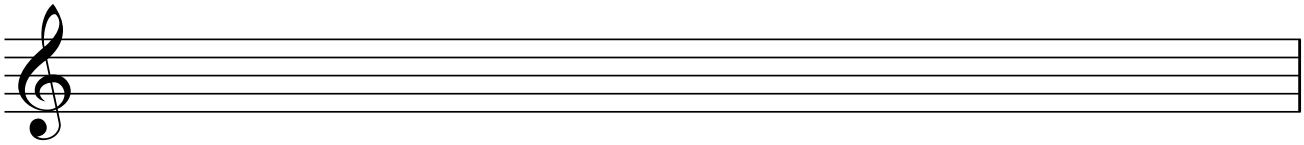

Oppgave 6)

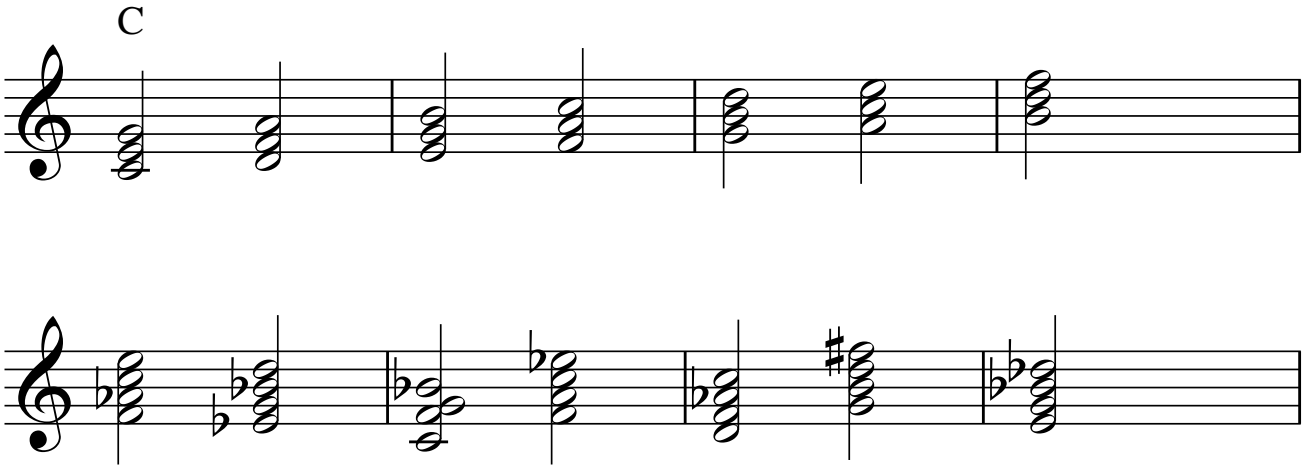

Sett besifring over disse akkordene

Oppgave 7) Noter disse akkordene i grunnstilling (bruk løse fortegn)

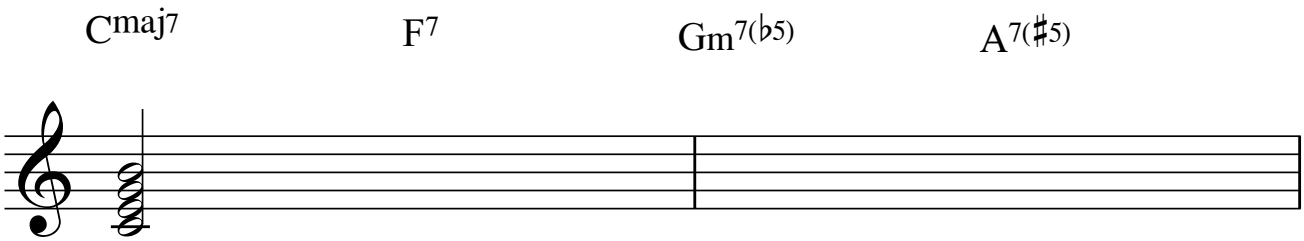

Am7(b5) A♭7 C7(sus4) D(add9)

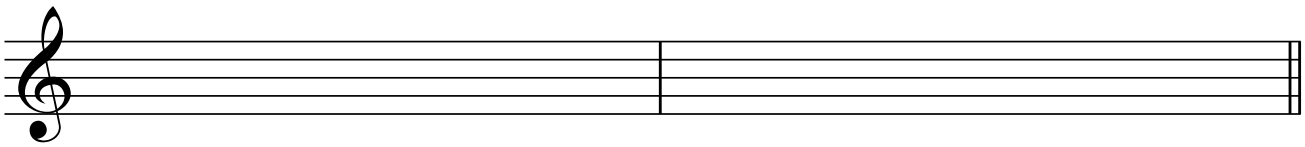

Oppgave 8)

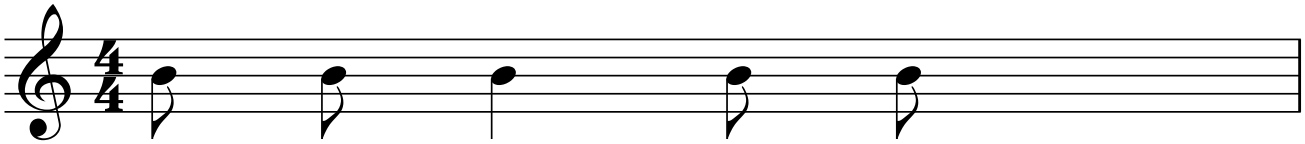

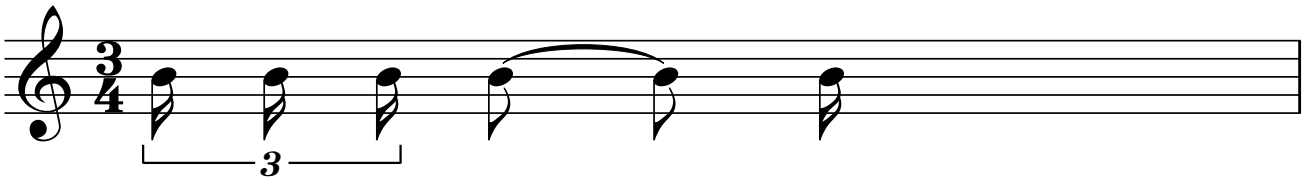

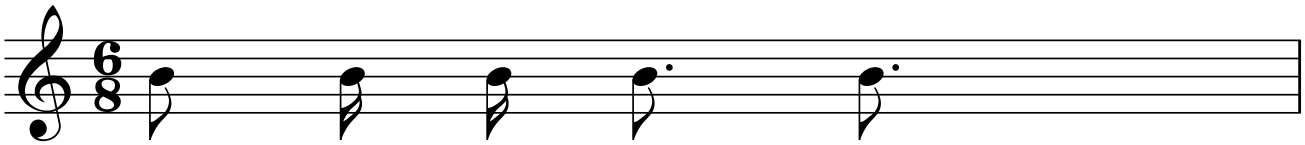

Sett inn pausetegn i slutten av takten
slik at takten blir fullstendig

Oppgave 9: Hva hører du?

| Intervall: | Treklanger: | Fireklanger: |
|---|---|---|
| 1) | 1) | 1) |
| 2) | 2) | 2) |
| 3) | 3) | 3) |
| 4) | 4) | 4) |

Oppgave 10:

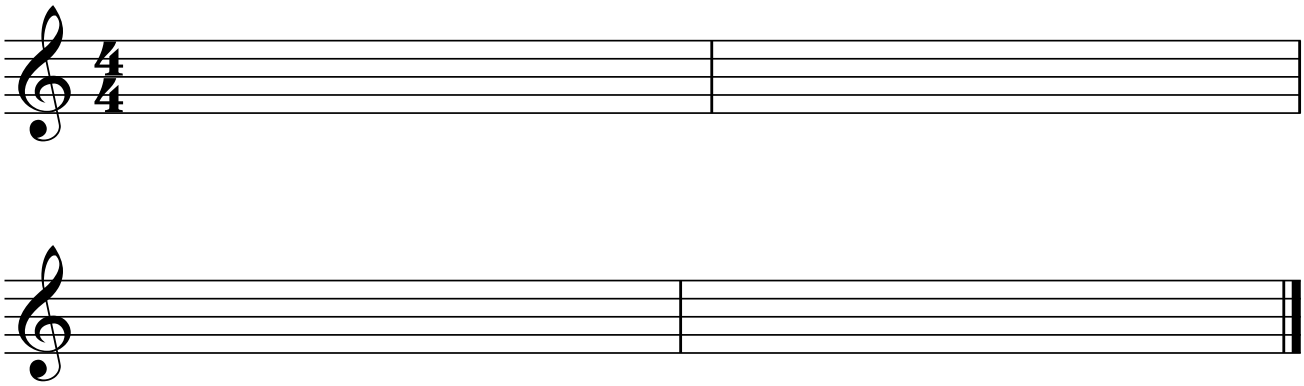

Melodidiktat

Oppgave 11:

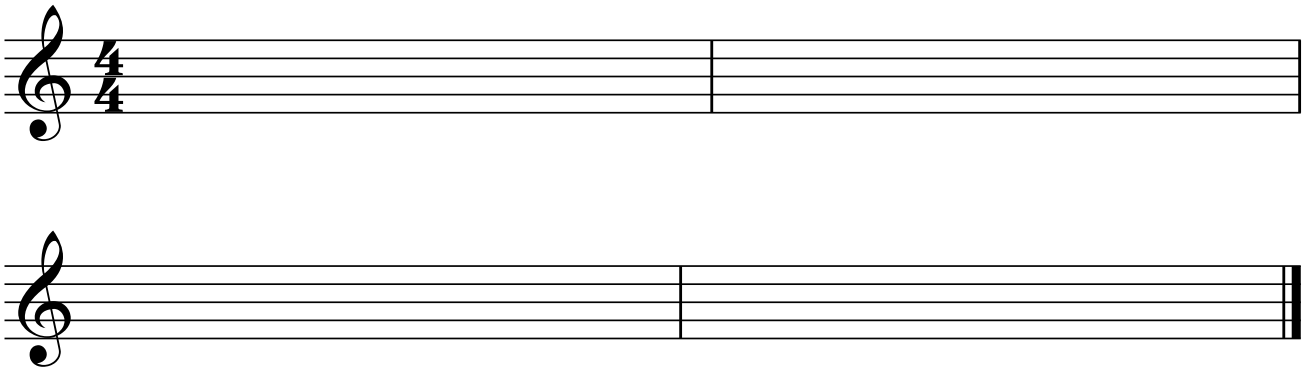

Rytmediktat